Transistor-Level Circuit Understanding

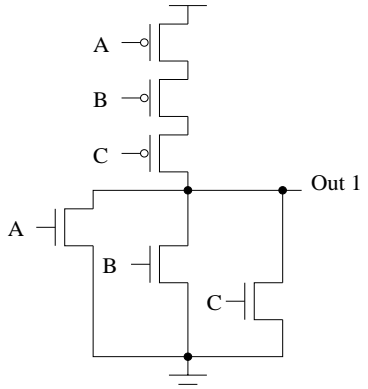

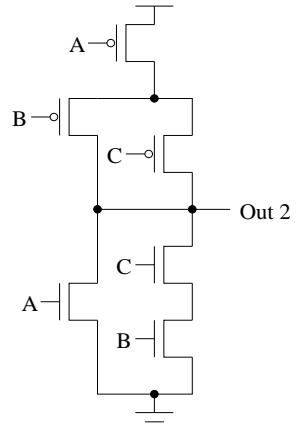

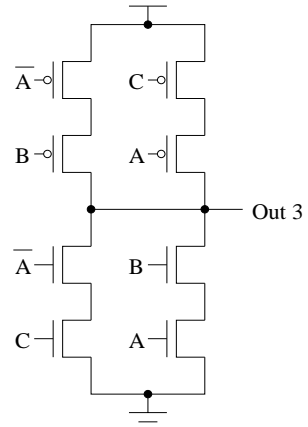

For each of the following switch level circuits, complete the truth table computed. If a floating or shorted output is detected, indicate that in the truth table. If no floats or shorts are detected, write the boolean expression computed by the circuit.

C	B	A	Out_1
0	0	0	
0	0	1	
0	1	0	
0	1	1	
1	0	0	
1	0	1	
1	1	0	
1	1	1	

C	B	A	Out_2
0	0	0	
0	0	1	
0	1	0	
0	1	1	
1	0	0	
1	0	1	
1	1	0	
1	1	1	

C	B	A	Out_3
0	0	0	
0	0	1	
0	1	0	
0	1	1	
1	0	0	
1	0	1	
1	1	0	
1	1	1	

$Out_1 =$ _____ $Out_2 =$ _____ $Out_3 =$ _____

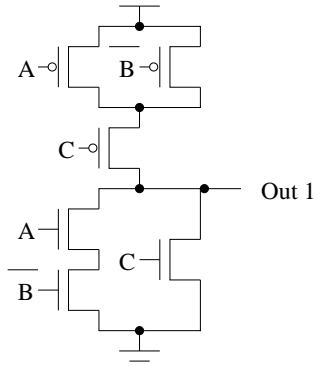

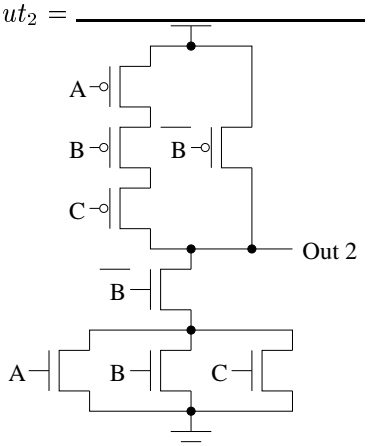

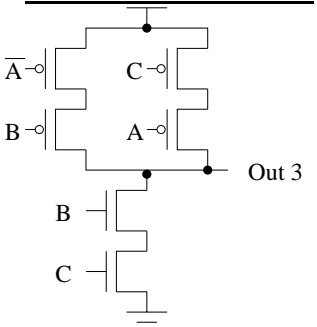

C	B	A	Out_1
0	0	0	
0	0	1	
0	1	0	
0	1	1	
1	0	0	
1	0	1	
1	1	0	
1	1	1	

C	B	A	Out_2
0	0	0	
0	0	1	
0	1	0	
0	1	1	
1	0	0	
1	0	1	
1	1	0	
1	1	1	

C	B	A	Out_3
0	0	0	
0	0	1	
0	1	0	
0	1	1	
1	0	0	
1	0	1	
1	1	0	
1	1	1	

$Out_1 =$ _____ $Out_2 =$ _____ $Out_3 =$ _____