Your Name (***please print***) _____

This exam will be conducted according to the Georgia Tech Honor Code. I pledge to neither give nor receive unauthorized assistance on this exam and to abide by all provisions of the Honor Code.

Signed _____

Instructions: This is a closed book, closed note exam. Calculators are not permitted.

If you have a question, raise your hand and I will come to you; do not leave your seat.

Please work the exam in pencil and do not separate the pages of the exam.

For maximum credit, show your work.

Good Luck!

1	2	3	4	total
30	20	30	20	100

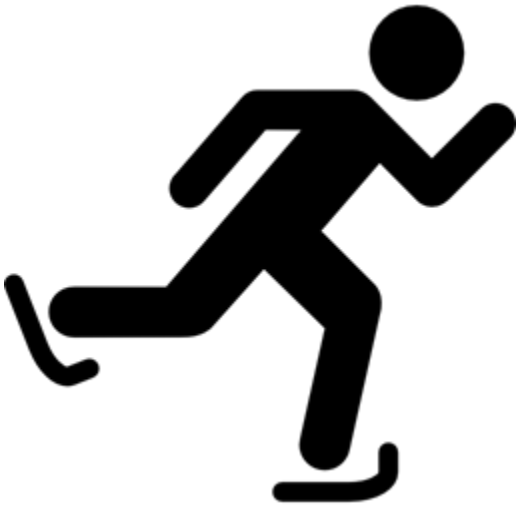

Problem 1 (3 parts, 30 points) Switch-level Design

Part A (12 points) For the expression below, create a switch level implementation using N and P type switches. Assume both inputs and their complements are available. Your design should contain no shorts or floats. Use as few transistors as possible.

$$OUTx = (A+\overline{B})\cdot(\overline{C}+\overline{D})\cdot E$$

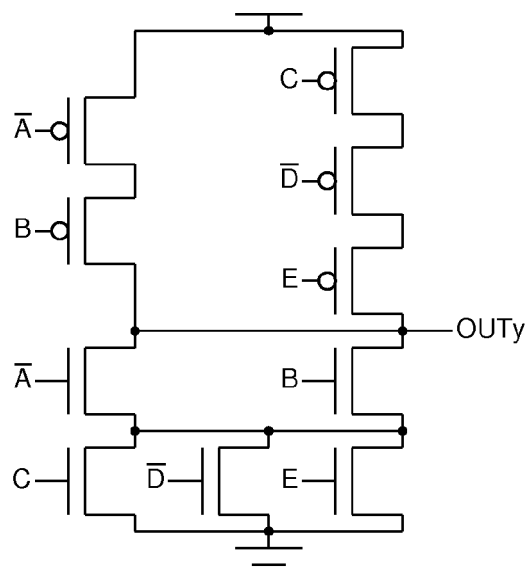

Part B (8 points) Given the circuit shown below right, what expression is $\overline{OUTy}$? (Hint: what does the pull down network implement?)

$$\overline{OUTy} =$$

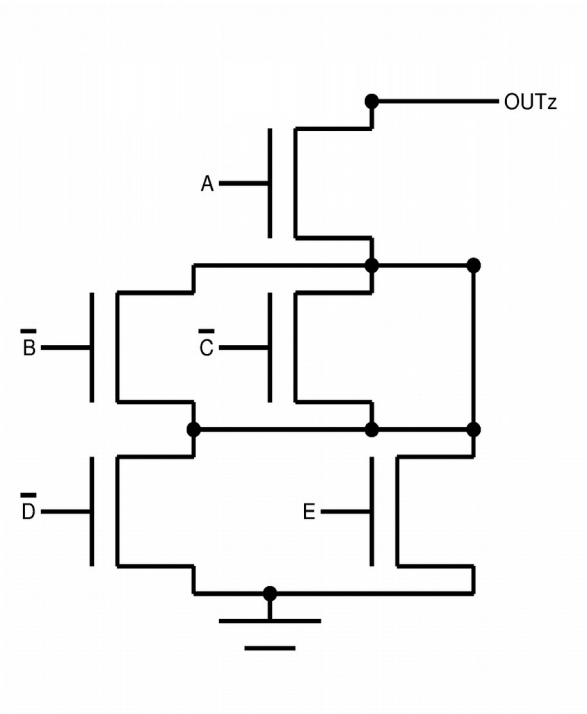

Part C (10 points) Given the pull-down network below, draw the missing pull-up network so that the circuit contains no floats or shorts. Assume both inputs and their complements are available. Also, write the Boolean expression computed by the completed circuit. (The expression should have complements only over the individual input signals, not over subexpressions.)

Out_Z = _____

Problem 2 (3 parts, 20 points) Boolean Algebra

Part A (5 points) Transform the following Boolean expression to a form where it can be implemented using switches (i.e., there should only be bars over input variables, not over operations). The behavior of the expression should remain unchanged. **Do not implement**.

$$Out_A = \overline{X + \overline{\left(Y + \overline{\left(\overline{Z} + W\right)}\right)} \cdot \left(\overline{P} + Q \cdot \overline{S}\right)}$$

$Out_A =$ _____

Part B (6 points) Derive a standard sum of products (using minterms) and a standard product of sums (using maxterms) expression for the truth table below. Every input should be in each minterm or maxterm.

A	B	C	$F_{(A,B,C)}$
0	0	0	1
0	0	1	0
0	1	0	1
0	1	1	1
1	0	0	0
1	0	1	0
1	1	0	1
1	1	1	1

Standard $SOP_{(MINTERMS)}$ = _____

Standard $POS_{(MAXTERMS)}$ = _____

Part C (9 points) Translate the following standard sum of products (which uses minterms) to the equivalent standard product of sums (using maxterms) by first filling in the truth table below and then deriving the standard product of sums from it.

Standard $SOP_{(MINTERMS)}$ = $A\overline{B}\,\overline{C} + \overline{A}\,B\,\overline{C} + \overline{A}\,\overline{B}\,C + \overline{A}\,B\,C + A\,B\,C$

A	B	C	$F_{(A,B,C)}$
0	0	0	
0	0	1	
0	1	0	
0	1	1	
1	0	0	
1	0	1	
1	1	0	
1	1	1	

Standard $POS_{(MAXTERMS)}$ = _____

Problem 3 (3 parts, 30 points) Mixed Logic Reengineering

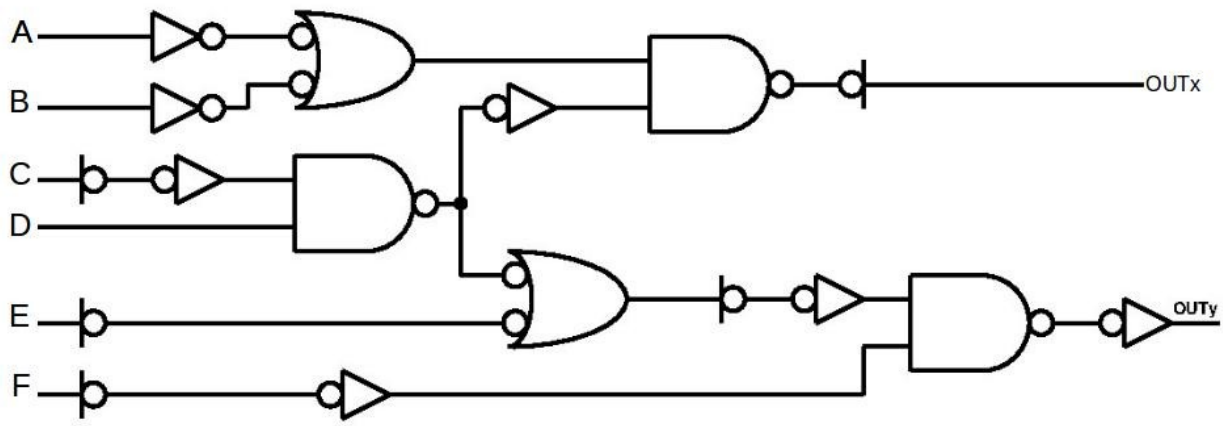

Part A (10 points) Write the output expression for the gate design shown above. Also determine the number of transistors used in its implementation.

OUTx = _____

OUTy = _____

transistors = _____

Part B (10 points) Reimplement the behavior below with a mixed logic design style using only NOR gates and inverters. Determine the number of switches used in this implementation.

transistors = _____

Part C (10 points) Implement the following expression using *only* OR gates and inverters. Then determine the number of transistors required. Use proper mixed logic notation. Do not modify the expression. Do not assume complements of inputs are available.

$$Out_Z = \overline{\overline{A}\cdot\overline{B}+\overline{\overline{C}\cdot\overline{D}}}+E$$

transistors = _____

Problem 4 (2 parts, 20 points) Karnaugh Maps

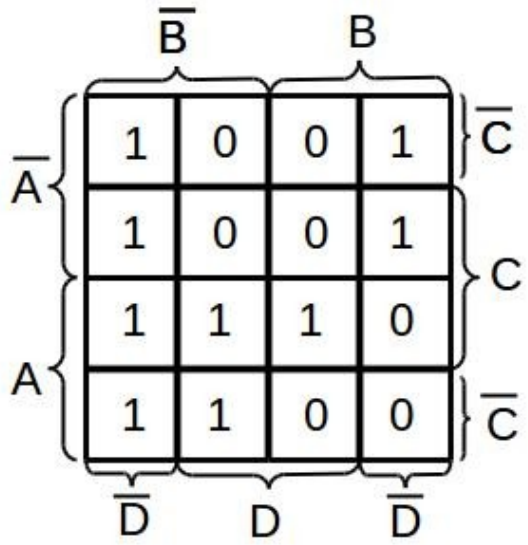

Part A (10 points) Given the following Karnaugh Map, circle and list all the prime implicants, indicating which are essential and write the simplified *sum-of-products* (SOP) expression.

Prime implicants:	Essential? Yes	Essential? No
_____	❑	❑
_____	❑	❑
_____	❑	❑
_____	❑	❑
_____	❑	❑
_____	❑	❑
_____	❑	❑

simplified *SOP* expression _____

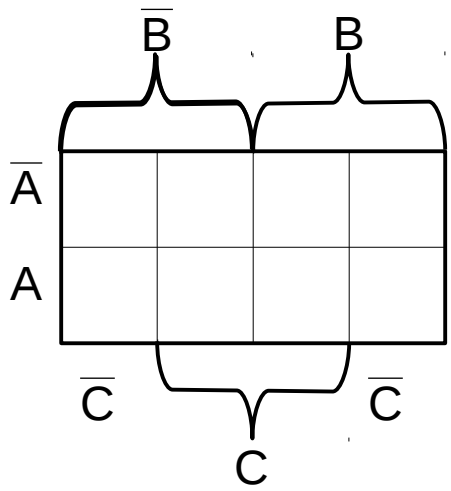

Part B (10 points) Simplify the following SOP expression using a Karnaugh Map. Circle and list all the prime implicants, indicating which are essential and write the *product-of-sums* (POS) expression.

$$Out = \overline{A}\,\overline{B}\,C + \overline{A}\,\overline{B}\,\overline{C} + \overline{A}\,B\,\overline{C}$$

Prime implicants:	Essential? Yes	Essential? No
_____	❑	❑
_____	❑	❑
_____	❑	❑
_____	❑	❑
_____	❑	❑
_____	❑	❑
_____	❑	❑

Simplified *POS* expression _____