ECE 2030 A 10:00am	Computer Engineering	Spring 2010
4 problems, 5 pages	Exam One	10 February 2010

Instructions: This is a closed book, closed note exam. Calculators are not permitted. If you have a question, raise your hand and I will come to you. Please work the exam in pencil and do not separate the pages of the exam. For maximum credit, show your work.
Good Luck!

Your Name (***please print***) _____

1	2	3	4	total
30	20	24	26	100

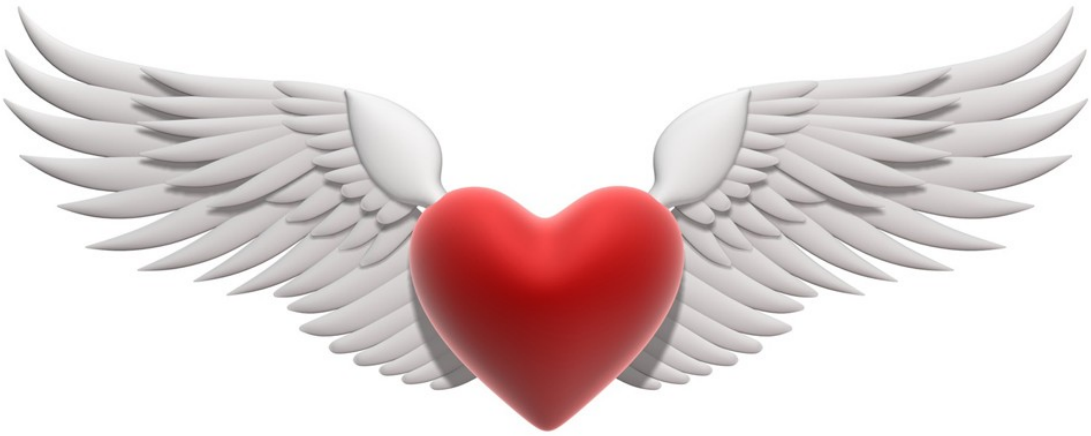

Problem 1

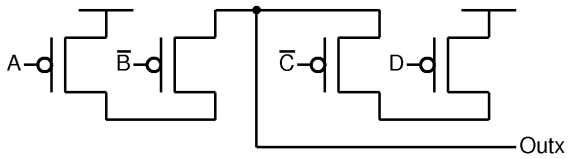

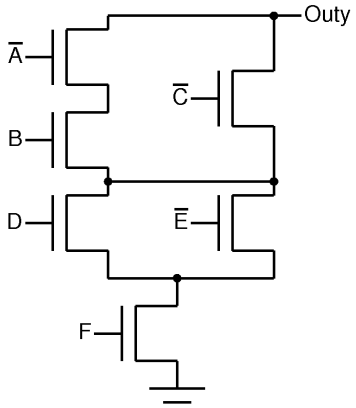

(3 parts, 30 points) Incomplete Circuits

The three parts below contain (A) a pull up network, (B) a pull down network, and (C) an expression to be implemented. For (A) and (B), complete the missing complementary switching networks so the circuit contains no floats or shorts and write the Boolean expression computed by the completed circuit. For (C), design the entire switching network. Assume the inputs and their complements are available.

OUTx =

OUTy =

OUTz = $A+\overline{B}\cdot(\overline{C}+D)$

Problem 2 (2 parts, 20 points) Boolean Algebra

Part A (12 points) Transform each of the following Boolean expressions to a form where they are ready for switch level implementation (i.e., there should only be bars over input variables, not over operations). The behavior of the expression should remain unchanged. **Do not implement**.

$OUT_X = \overline{\overline{A} + \overline{B \cdot C} + D}$ _____

$OUT_Y = \overline{A \cdot \overline{\overline{B}}} \cdot \overline{C \cdot \overline{D} + E}$ _____

Part B (8 points) Derive a canonical sum of products (using minterms) and a product of sums (using maxterms) expression for the truth table below.

A	B	C	$F_{(A,B,C)}$
0	0	0	1
1	0	0	0
0	1	0	1
1	1	0	0
0	0	1	1
1	0	1	1
0	1	1	1
1	1	1	0

$SOP_{(MINTERMS)}$ = _____

$POS_{(MAXTERMS)}$ = _____

Problem 3 (3 parts, 24 points) Karnaugh Maps

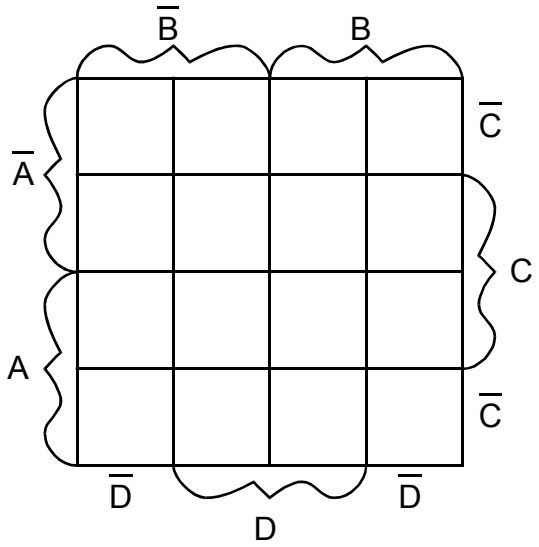

Part A (12 points) For the follow expression, derive a simplified ***sum of products*** expression using a Karnaugh Map. Circle and list *all* prime implicants, indicating which are essential.

$$Out = \overline{A}\cdot\overline{C}\cdot\overline{D} + \overline{A}\cdot\overline{B}\cdot C + A\cdot C\cdot\overline{D} + B\cdot\overline{C}\cdot\overline{D} + A\cdot\overline{B}\cdot C\cdot D$$

prime implicants	essential? yes	essential? no
	☐	☐
	☐	☐
	☐	☐
	☐	☐
	☐	☐
	☐	☐
	☐	☐
	☐	☐

simplified SOP expression _____

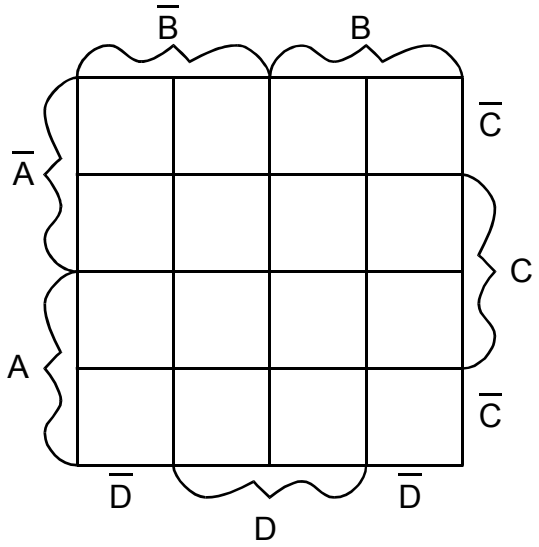

Part A (12 points) For the follow expression, derive a simplified ***product of sums*** expression using a Karnaugh Map. Circle and list all prime implicants, indicating which are essential.

$$Out = (A+B+C)\cdot(\overline{B}+C+\overline{D})\cdot(A+\overline{B}+D)\cdot(\overline{A}+B+C+\overline{D})$$

prime implicants	essential? yes	essential? no
	☐	☐
	☐	☐
	☐	☐
	☐	☐
	☐	☐
	☐	☐
	☐	☐
	☐	☐

simplified POS expression _____

Problem 4 (3 parts, 26 points) Mixed Logic Design

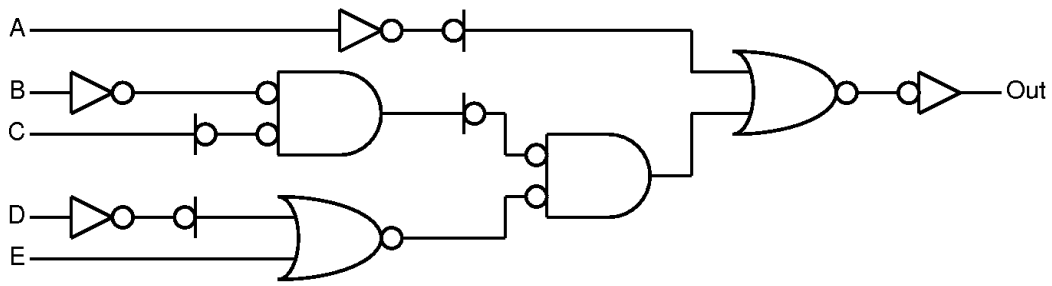

Part A (8 points) The following design has no supporting documentation. Derive the desired Boolean expression and the implementation cost (in CMOS transistors).

Out = _____

transistors = _____

Part B (10 points) Now reimplement this expression using NAND gates and inverters. Use proper mixed logic notation. Determine the cost of this implementation (in transistors).

transistors = _____

Part C (8 points) Implement the following expression using only AND and NOT gates. Use proper mixed logic notation. Determine the cost of this implementation (in transistors).

$$Out = \overline{\overline{A} + B \cdot C + \overline{D}}$$

transistors = _____