ECE 2030 1:00pm	Computer Engineering	Spring 2010
5 problems, 6 pages	Final Exam	5 May 2010

Instructions: This is a closed book, closed note exam. Calculators are not permitted. If you have a question, raise your hand and I will come to you. Please work the exam in pencil and do not separate the pages of the exam. For maximum credit, show your work.
Good Luck!

Your Name (***please print***) _____

1	2	3	4	5	total
30	32	26	24	23	135

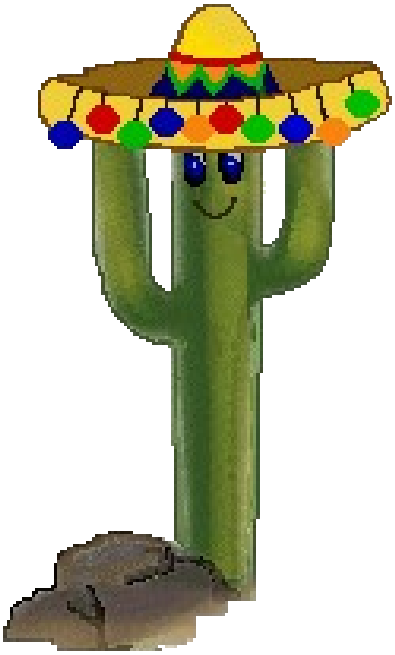

Problem 1 (3 parts, 30 points) **Instruction Formats, Etc.**

Part A (9 points) Consider the instruction set architecture below with fields containing zeros.

000 0000	00 0000	00 0000	0 0000 0000 0000
opcode	dest. reg.	source 1 reg.	immediate value

What is the maximum number of opcodes? _____

What is the number of registers? _____

What is the range of the signed immediate value? _____

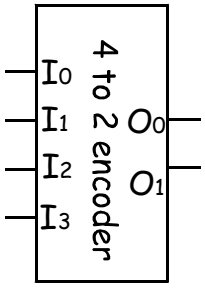

Part B (9 points) Suppose the circuit below has the following input priority: $I_1 > I_3 > I_0 > I_2$. Complete the truth table by filling in the input values that would produce the given outputs and derive a simplified expression for O_1.

I_3	I_2	I_1	I_0	V	O_1	O_0
				0	X	X
				1	0	0
				1	0	1
				1	1	0
				1	1	1

O_1 = _____

Part C (12 points) For each problem below, compute the operations using the rules of arithmetic, and indicate whether an overflow occurs assuming all numbers are expressed using a **six bit unsigned** and **six bit two's complement** representations.

	101101 + 10101	11010 + 10111	10001 - 111010	110101 - 11110
result				
unsigned error?				
signed error?				

Problem 2 (4 parts, 32 points) **Dueling Designs**

For each part implement the specified device. **Label all inputs and outputs.**

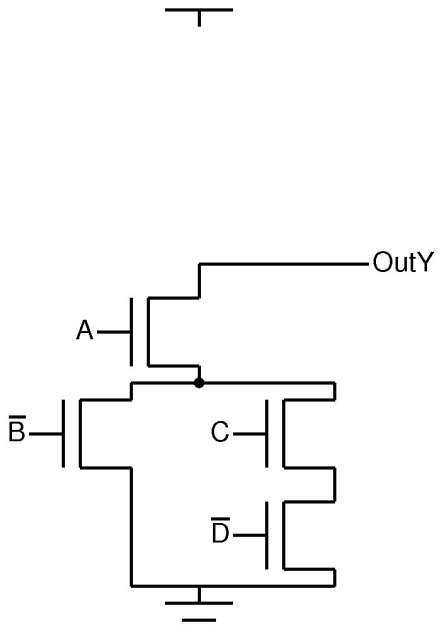

Part A (8 points) Complete the incomplete circuit below using N and P type switches and write the expression for Out_Y.

Part B (8 points) Implement the expression in mixed logic notation using NOR gates.

$$OUT_Z = \overline{(A + \overline{B + C}) \cdot \overline{D}}$$

Part C (8 points) Implement a 2 to 1 MUX using a 1 to 2 decoder and basic gates (AND, OR, NAND, NOR, NOT, & XOR).

Part D (8 points) Implement a divide by four counter using toggle cells and minimum additional basic gates.

Problem 3 (3 parts, 26 points) **Microcode**

Using the supplied datapath, write microcode fragments to accomplish the following procedures. Express all values, except memory addresses, in hexadecimal notation. Use 'X' when a value is don't cared. For maximum credit, complete the description field. **In each part, modify only registers 7 & 8.**

Part A (5 points) $R_7 = (R_8 - 15)/512$

#	X	Y	Z	rwe	im en	im va	au en	s/$\overline{a}$	lu en	lf	su en	st	ld en	st en	r/$\overline{w}$	msel	description
1																	
2																	
3																	

Part B (15 points) Compute mem[4000] ⊕ R_3 and store the result in mem[4004]. ⊕ **means bitwise logical XOR.**

#	X	Y	Z	rwe	im en	im va	au en	s/$\overline{a}$	lu en	lf	su en	st	ld en	st en	r/$\overline{w}$	msel	description
1																	
2																	
3																	
4																	
5																	
6																	

Part C (6 points) $R_7 = 18 \cdot R_8$ (multiply R_8 by 18)

#	X	Y	Z	rwe	im en	im va	au en	s/$\overline{a}$	lu en	lf	su en	st	ld en	st en	r/$\overline{w}$	msel	description
1																	
2																	
3																	
4																	

Problem 4 (3 parts, 24 points) **Storage**

Part A (12 points) Consider a **4 Gbit** DRAM chip organized as **64 million addresses** of **64-bit words**. Assume both the DRAM cell and the DRAM chip are square. The column number and offset concatenate to form the memory address. Using the organization approach discussed in class, answer the following questions about the chip. *Express all answers in decimal (not powers of two)*.

total number of bits in address _____

number of columns _____

column decoder required (*n* to *m*) _____

number of words per column _____

type of mux required (*n* to *m*) _____

number of address lines in column offset _____

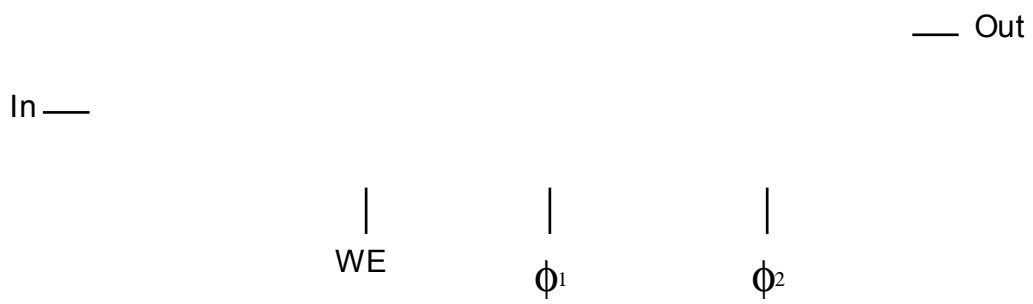

Part B (6 points) Implement a register below using *only* latches, pass gates, and inverters (all in icon form). Complete the behavior table at right. Recall that the CLK signal indicates a full Φ_1 Φ_2 cycle; so the output should be the value at the end of a cycle (for the given inputs).

In	WE	Clk	Out	$\overline{\text{Out}}$
A	0	↑↓		
A	1	↑↓		

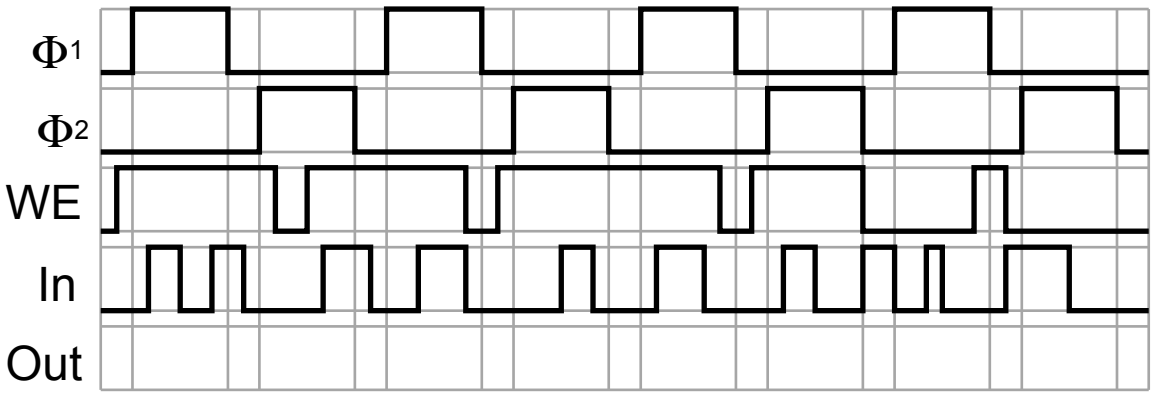

Part C (6 points) Assume the following signals are applied to a register with write enable. Draw the output signal **Out**. Draw a vertical line where **In** is sampled. *Assume **Out** is initially zero.*

Problem 5 (2 parts, 23 points) **Assembly Language Programming**

Part A (15 points) Write a MIPS subroutine `CountX` that reads in a vector of integers and counts the number of elements that have the value X (given in register $1), placing the total count in register $2. Assume the length of the vector (# of integer elements) is stored in register $4 and the base address of the vector is in register $5. *The size of the vector may be 0.* Follow the steps outlined in the comments in the rightmost column below. **You may modify only registers $2 through $5**.

label	instruction	comment
`CountX:`		`# clear match count ($2 = 0)`
		`# compute end addr: scale vector`
		`# length by 4 and add to base address`
		`# (2 instructions)`
`Loop:`		`# if current elem addr = end address,`
		`# then exit loop`
		`# load current vector elem`
		`# if current elem != X then Skip`
		`# else increment match count`
`Skip:`		`# inc vector ptr to next elem`
		`# loop back`
`Exit:`		`# return to caller`

Part B (8 points) Consider the following code fragment.

address	label	instruction
1000		`addi $10, $0, 0`
1004	`Loop2:`	`lw  $1, ($12)`
1008		`jal  CountX`
1012		`slt  $9, $2, $10`
1016		`bne  $9, $0, Continue`
1020		`add  $10, $2, $0`
1024	`Continue:`	`addi $12, $12, 4`
1028		`...`

1. What is the branch offset (in bytes) for the `bne` instruction at 1016? _____

If $10 holds M and $2 holds the result R of subroutine CountX, what simple mathematical expression do instructions at addresses 1012-1020 compute (express your answer in terms of M and R, not registers)?

2. Instructions 1012-1020 compute _____

What is the value of $31 after the `jal` instruction at 1008 is executed?

3. The value of $31 = _____